PRÁCTICA Nº : VISUALIZACIÓN DE PEZAS

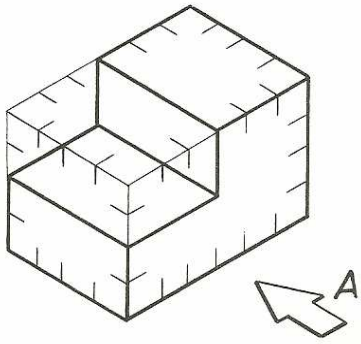

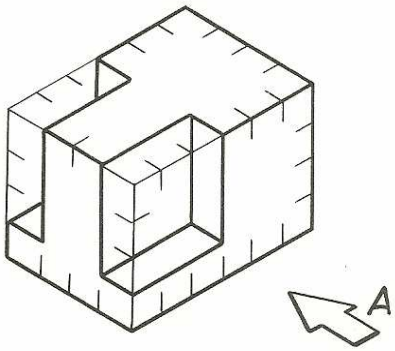

Debuxar, sobre a cuadrícula proporcionada, as tres vistas (alzado, planta e perfil) das seguintes pezas segundo a dirección indicada do alzado. Se houbese arestas ocultas, trazar en liña discontinua. As unidades da perspectiva equivalen a 1cm.

NOME: GRUPO: