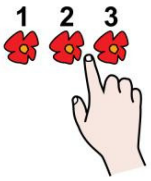

Vamos a contar

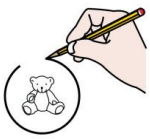

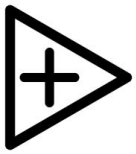

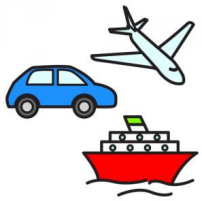

RODEA LOS MEDIOS DE TRANSPORTE

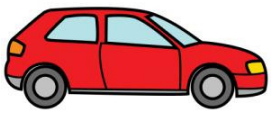

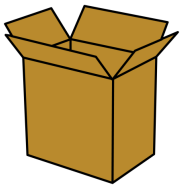

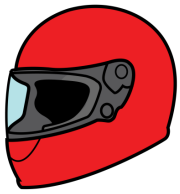

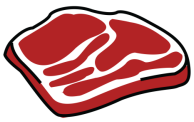

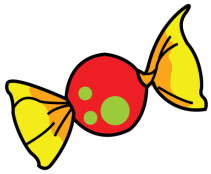

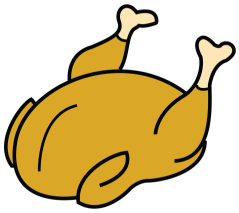

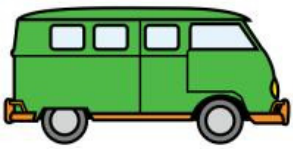

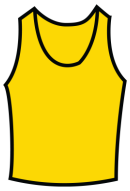

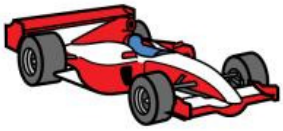

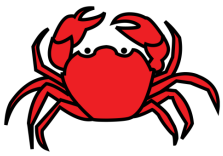

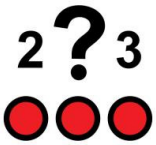

¿CUÁNTOS HAY?

Autor pictogramas: Sergio Palao **Procedencia:** ARASAAC http://catedu.es/arasaac/ **Licencia:** CC (BY-NC-SA)

Autora: Amaya Padilla Collado http://www.garachicoenclave.blogspot.com

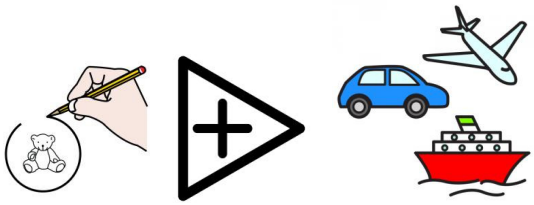

RODEA LOS MEDIOS DE TRANSPORTE

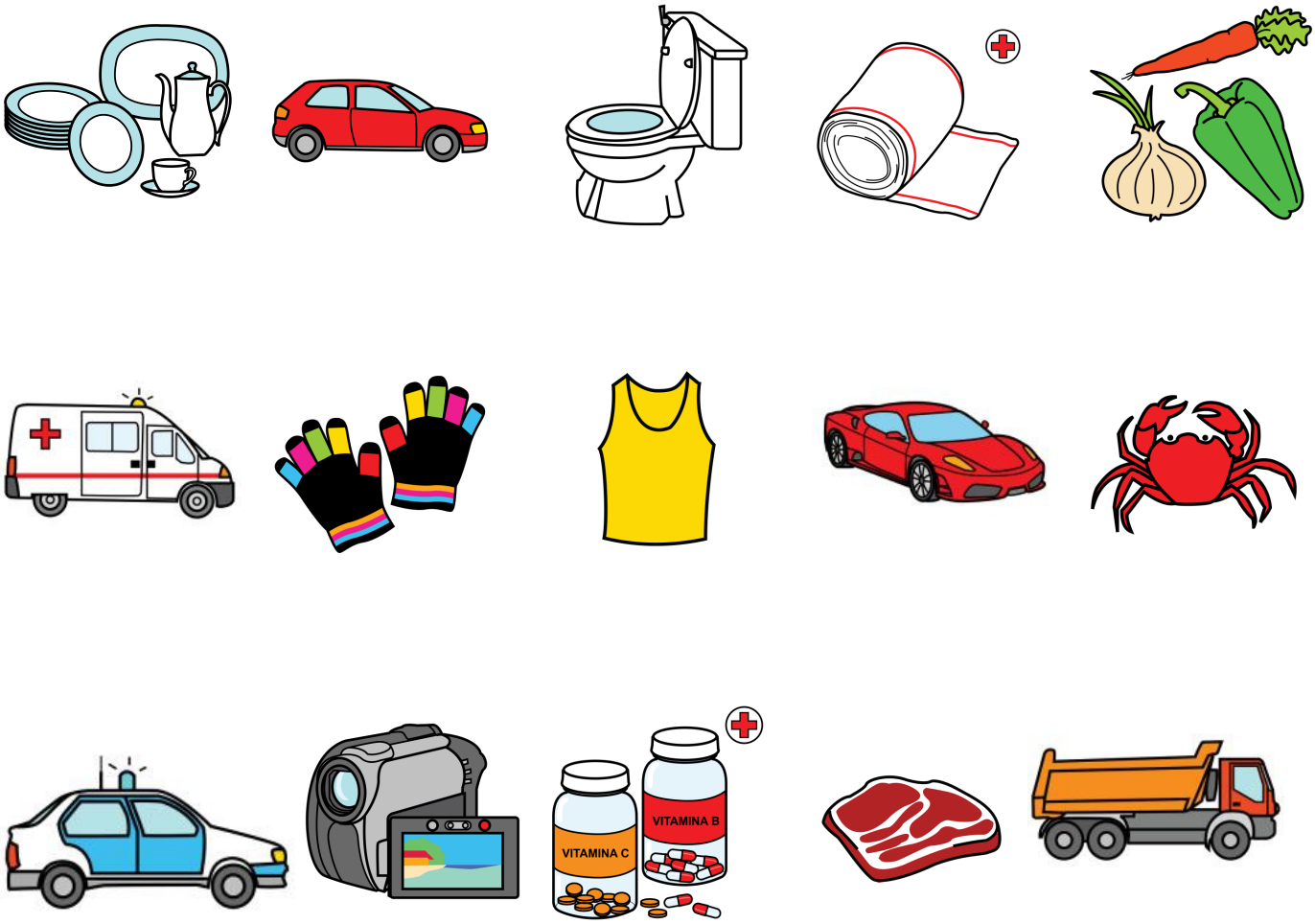

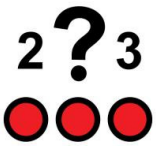

¿CUÁNTOS HAY?

Autor pictogramas: Sergio Palao **Procedencia:** ARASAAC http://catedu.es/arasaac/ **Licencia:** CC (BY-NC-SA)

Autora: Amaya Padilla Collado http://www.garachicoenclave.blogspot.com

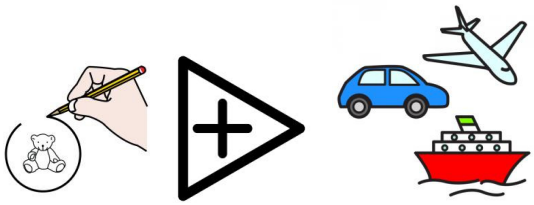

RODEA LOS MEDIOS DE TRANSPORTE

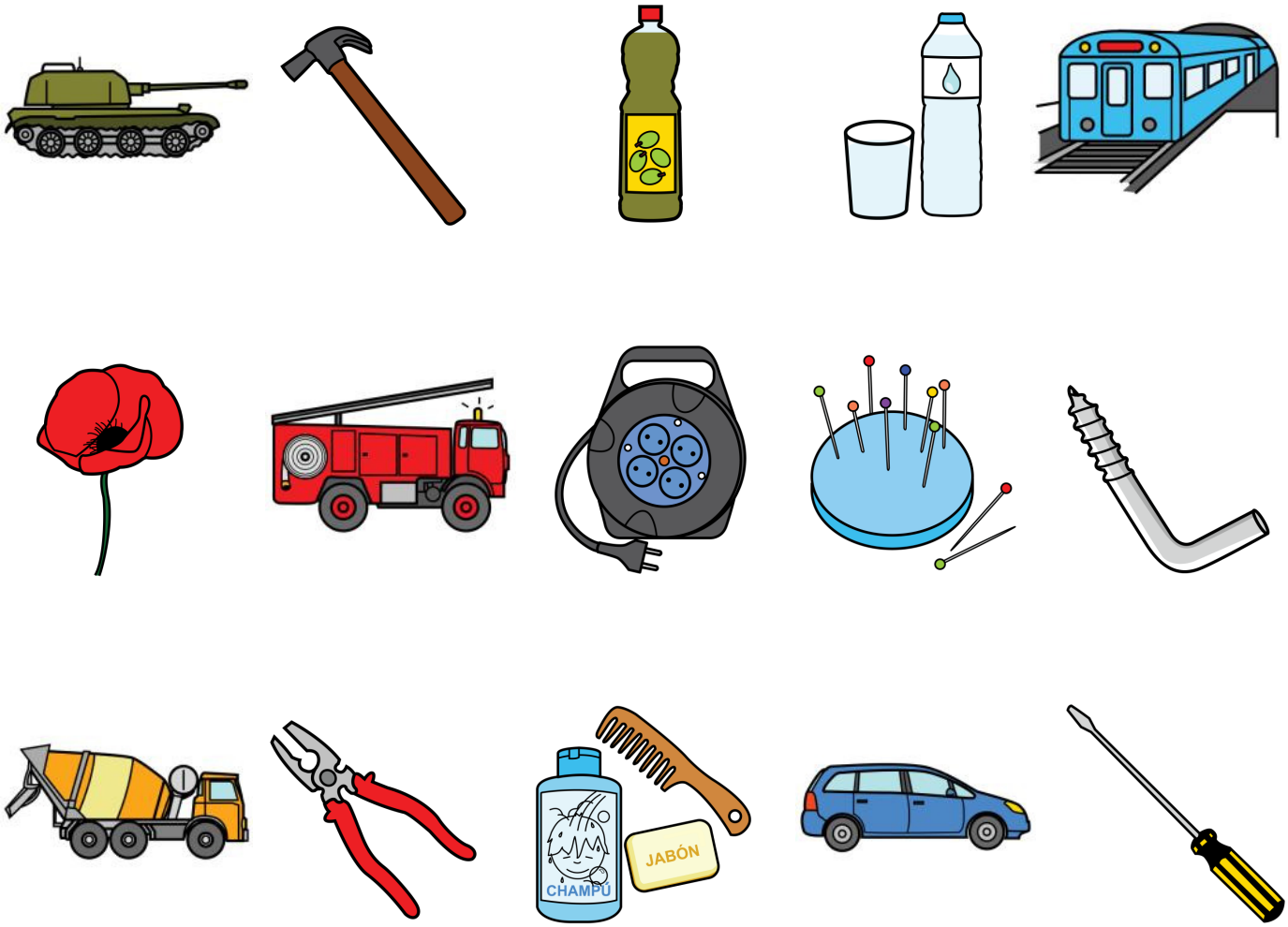

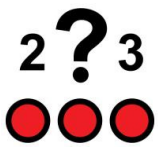

¿CUÁNTOS HAY?

Autor pictogramas: Sergio Palao **Procedencia:** ARASAAC http://catedu.es/arasaac/ **Licencia:** CC (BY-NC-SA)

Autora: Amaya Padilla Collado http://www.garachicoenclave.blogspot.com

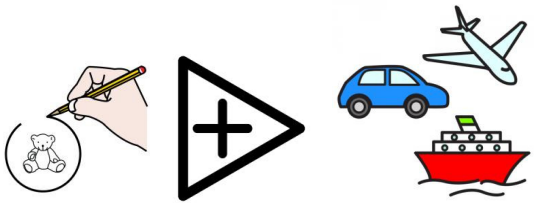

RODEA LOS MEDIOS DE TRANSPORTE

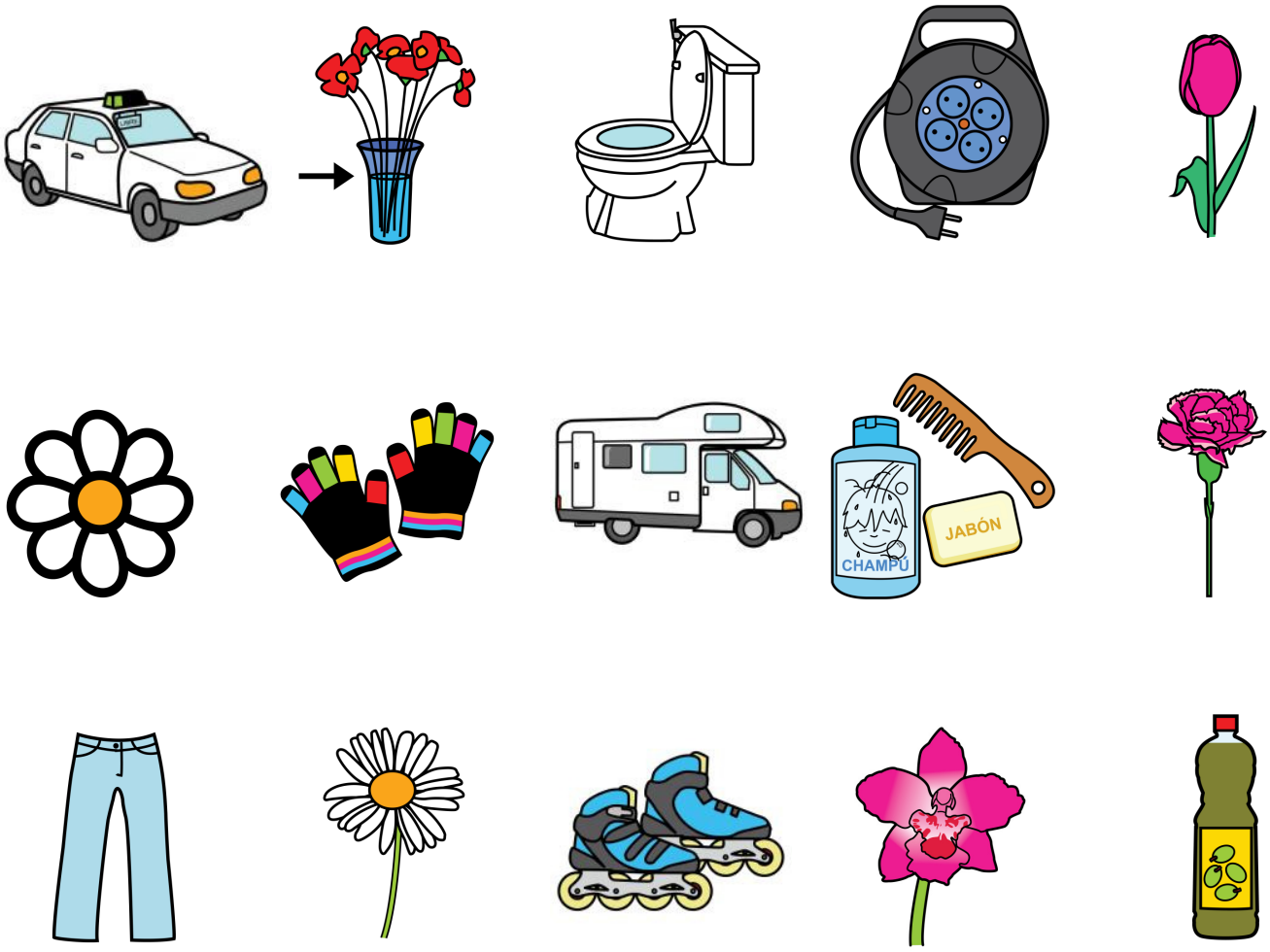

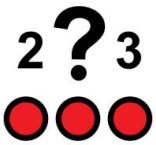

¿CUÁNTOS HAY?

Autor pictogramas: Sergio Palao **Procedencia:** ARASAAC http://catedu.es/arasaac/ **Licencia:** CC (BY-NC-SA)

Autora: Amaya Padilla Collado http://www.garachicoenclave.blogspot.com

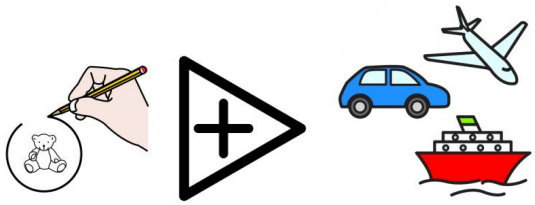

RODEA LOS MEDIOS DE TRANSPORTE

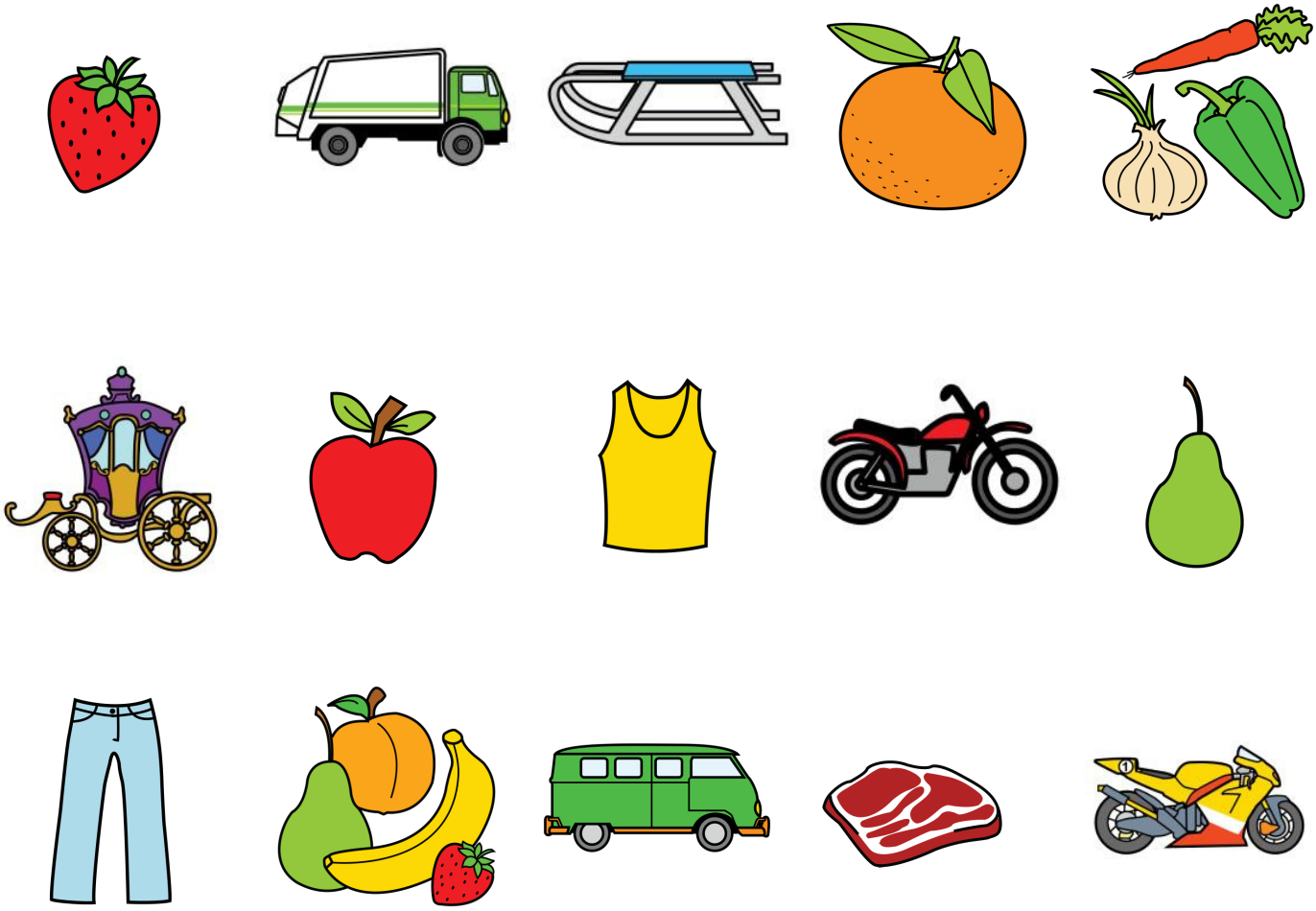

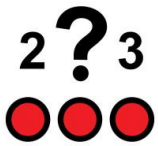

¿CUÁNTOS HAY?

Autor pictogramas: Sergio Palao **Procedencia:** ARASAAC http://catedu.es/arasaac/ **Licencia:** CC (BY-NC-SA)

Autora: Amaya Padilla Collado http://www.garachicoenclave.blogspot.com

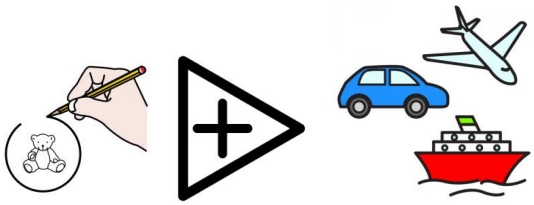

RODEA LOS MEDIOS DE TRANSPORTE

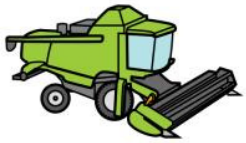
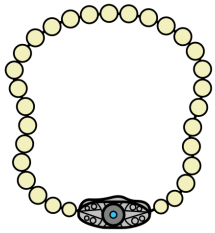
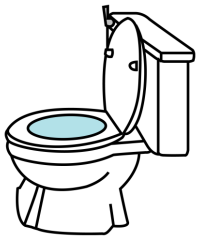
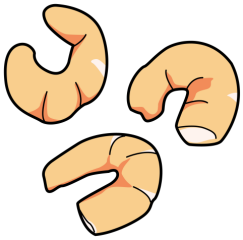
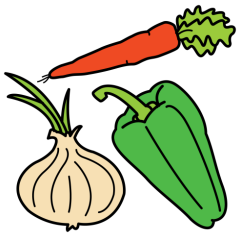

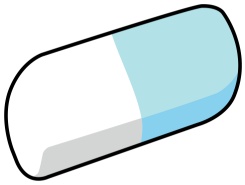
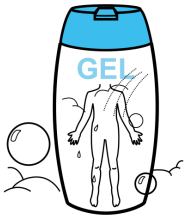

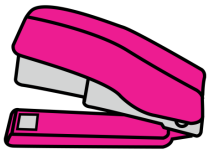
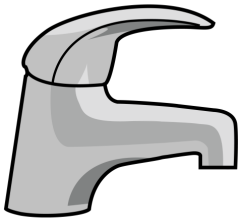
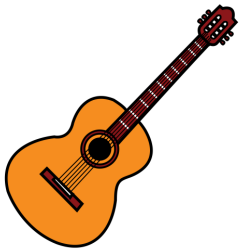

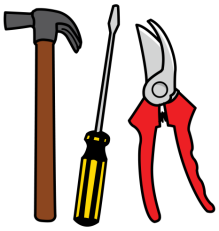
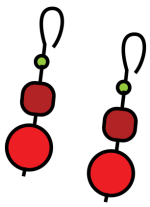
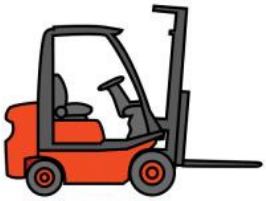
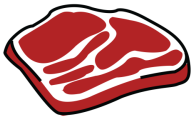
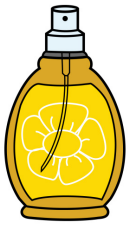

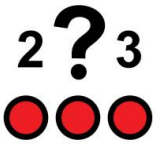

¿CUÁNTOS HAY?

Autor pictogramas: Sergio Palao **Procedencia:** ARASAAC http://catedu.es/arasaac/ **Licencia:** CC (BY-NC-SA)

Autora: Amaya Padilla Collado http://www.garachicoenclave.blogspot.com

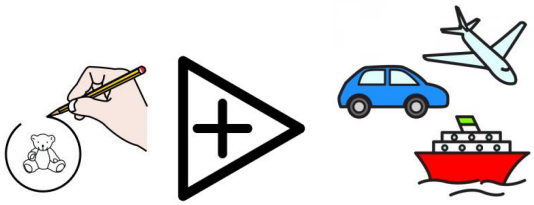

RODEA LOS MEDIOS DE TRANSPORTE

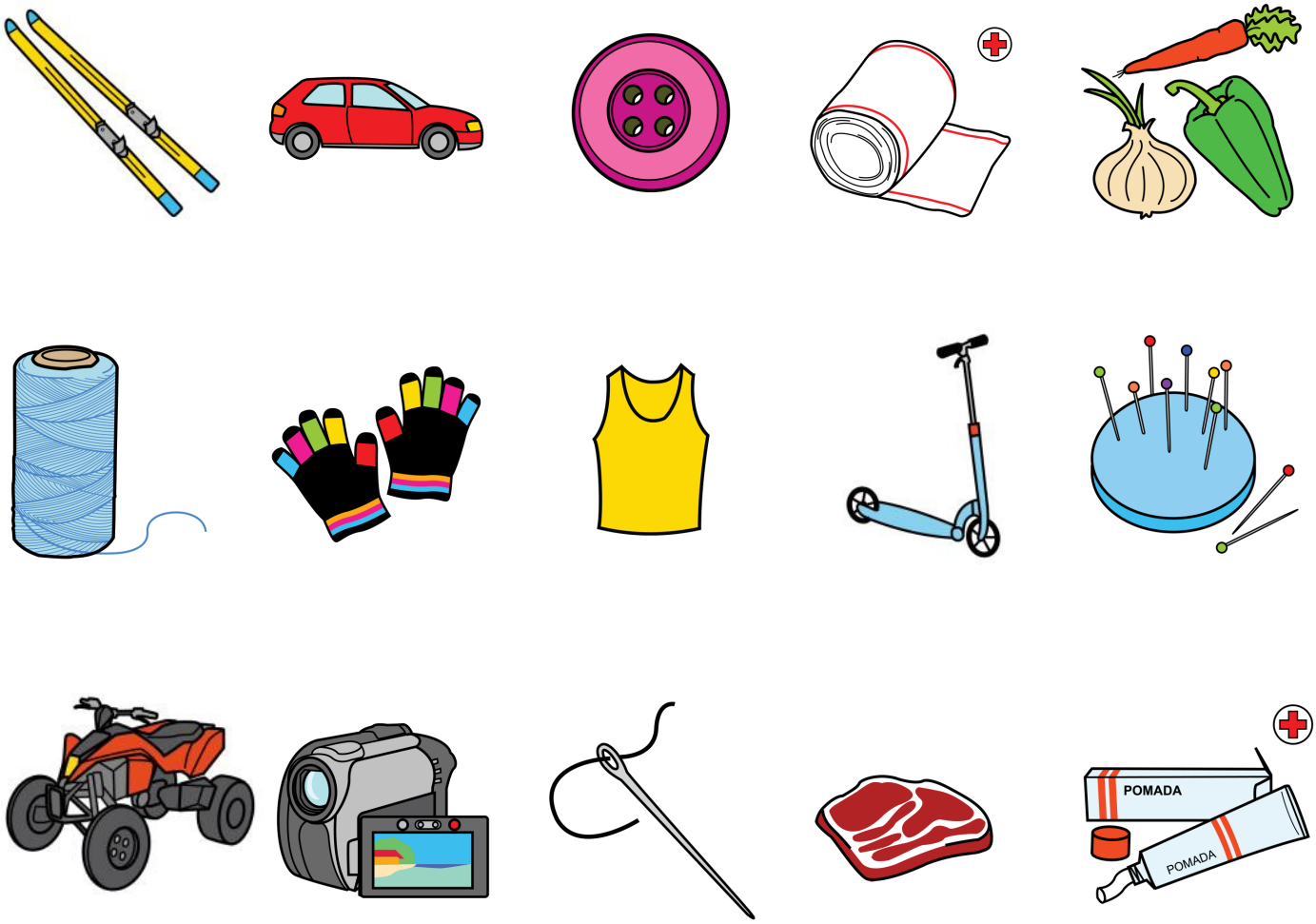

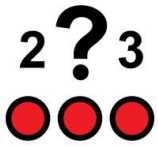

¿CUÁNTOS HAY?

Autor pictogramas: Sergio Palao **Procedencia:** ARASAAC http://catedu.es/arasaac/ **Licencia:** CC (BY-NC-SA)

Autora: Amaya Padilla Collado http://www.garachicoenclave.blogspot.com

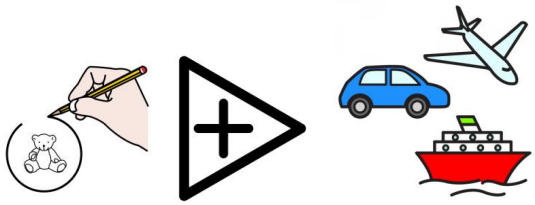

RODEA LOS MEDIOS DE TRANSPORTE

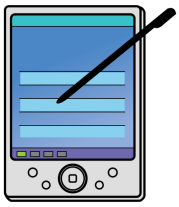
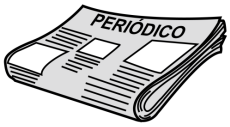

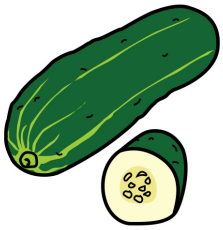
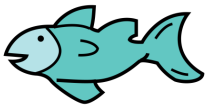
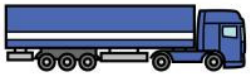
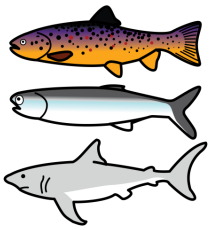
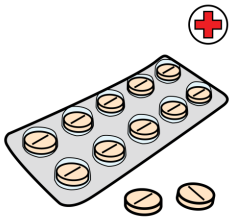
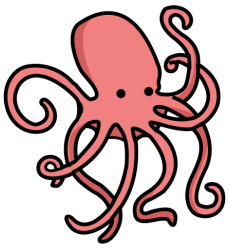
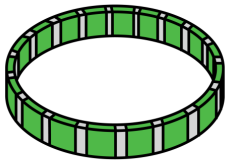
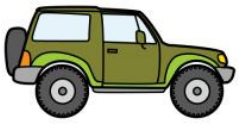
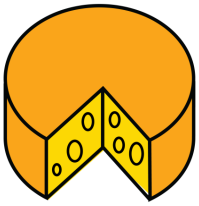
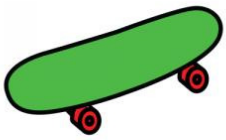
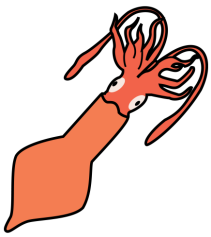
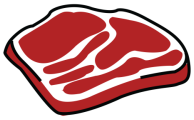
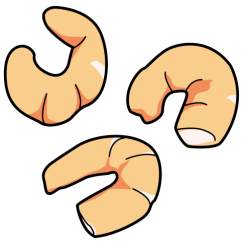

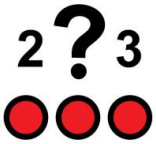

¿CUÁNTOS HAY?

Autor pictogramas: Sergio Palao **Procedencia:** ARASAAC http://catedu.es/arasaac/ **Licencia:** CC (BY-NC-SA)

Autora: Amaya Padilla Collado http://www.garachicoenclave.blogspot.com

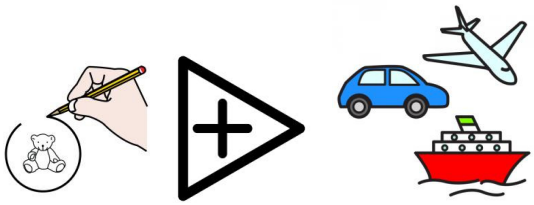

RODEA LOS MEDIOS DE TRANSPORTE

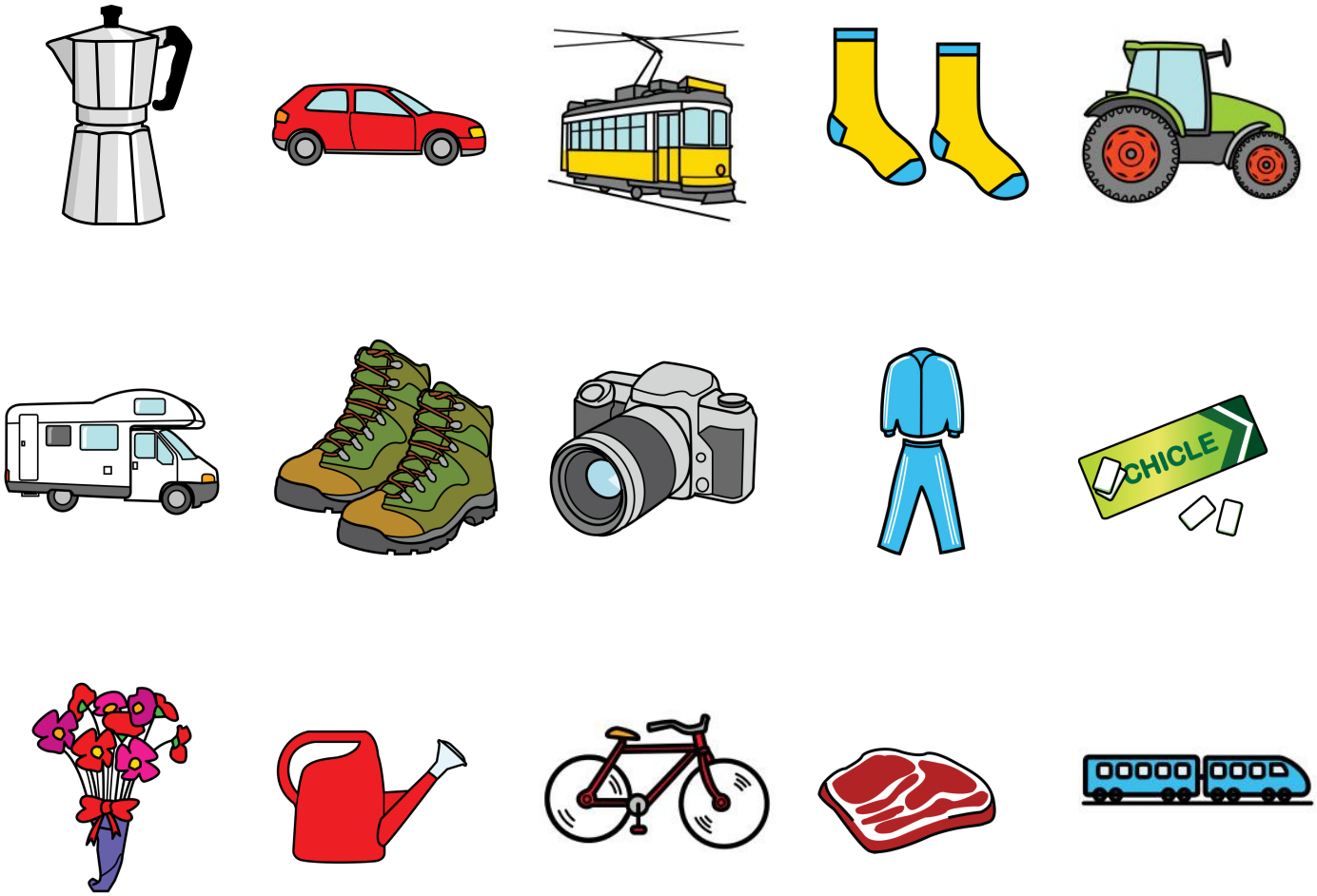

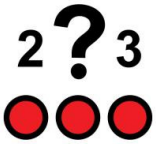

¿CUÁNTOS HAY?

Autor pictogramas: Sergio Palao **Procedencia:** ARASAAC http://catedu.es/arasaac/ **Licencia:** CC (BY-NC-SA)

Autora: Amaya Padilla Collado http://www.garachicoenclave.blogspot.com

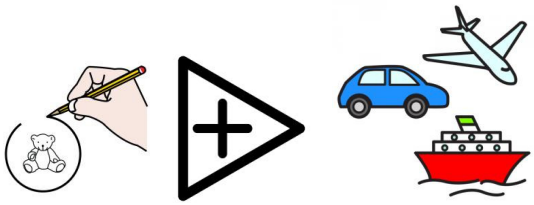

RODEA LOS MEDIOS DE TRANSPORTE

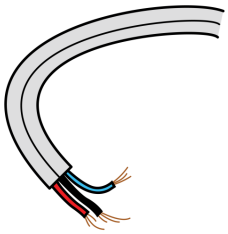
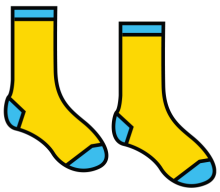
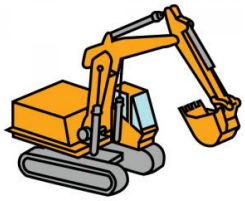
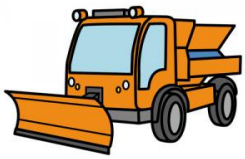
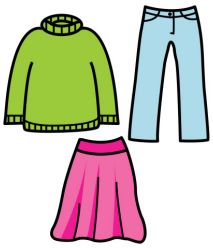
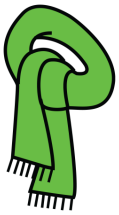
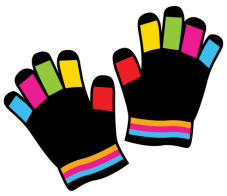
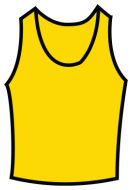
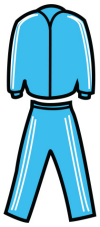
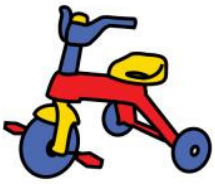
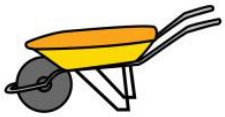
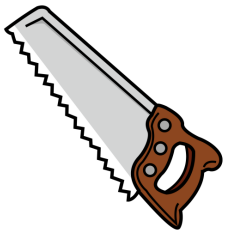
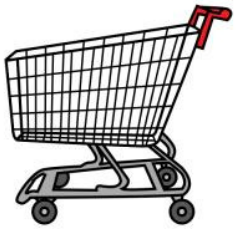
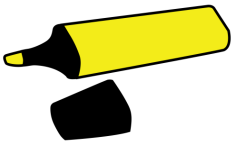
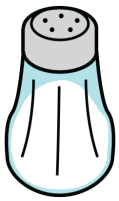

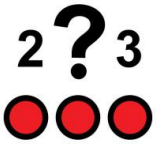

¿CUÁNTOS HAY?

Autor pictogramas: Sergio Palao **Procedencia:** ARASAAC http://catedu.es/arasaac/ **Licencia:** CC (BY-NC-SA)

Autora: Amaya Padilla Collado http://www.garachicoenclave.blogspot.com