What time is it?

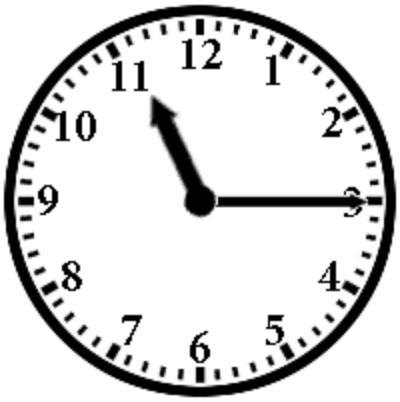

It's

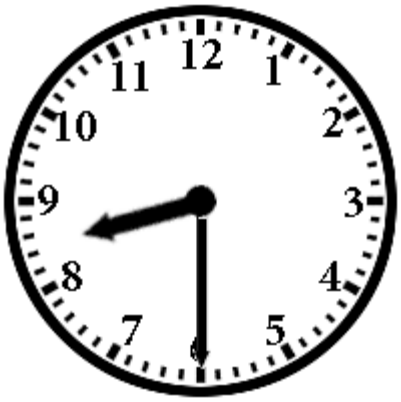

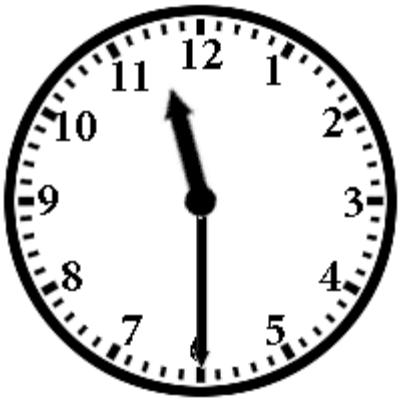

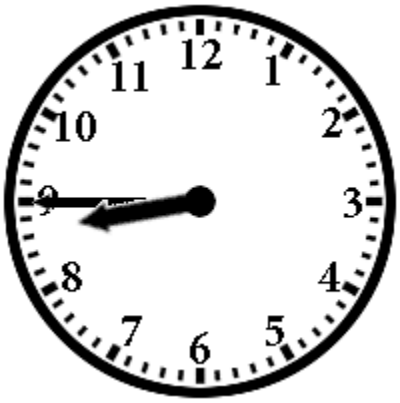

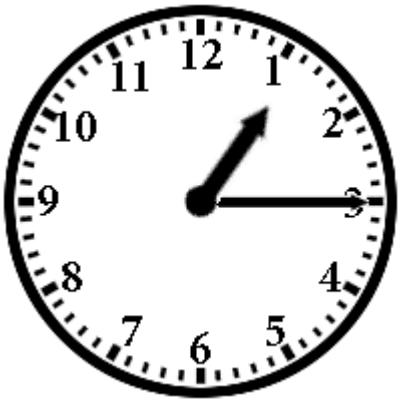

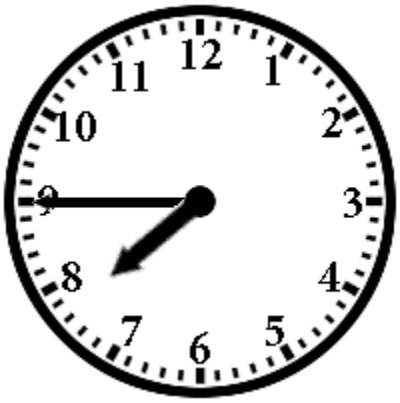

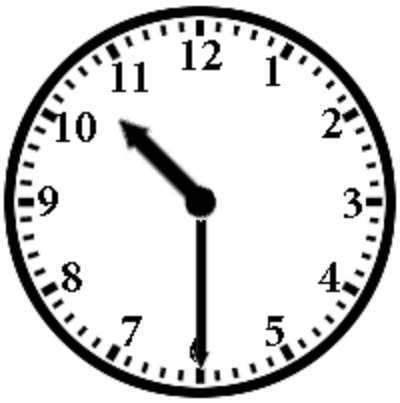

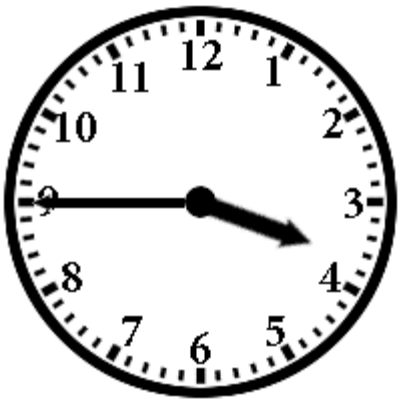

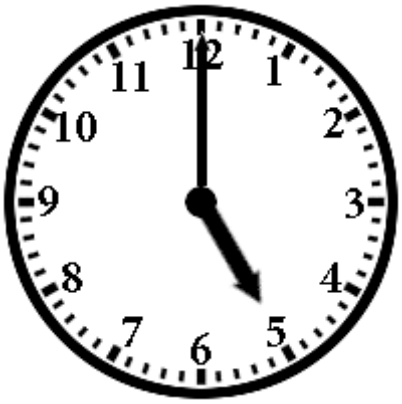

What time is it?

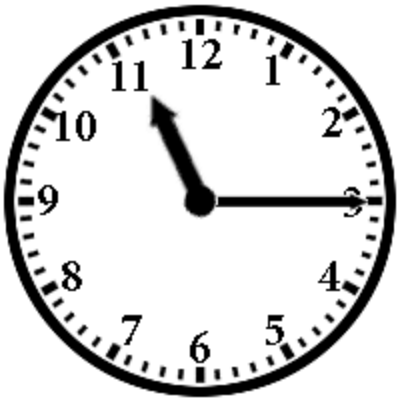

It's a quarter past eleven.

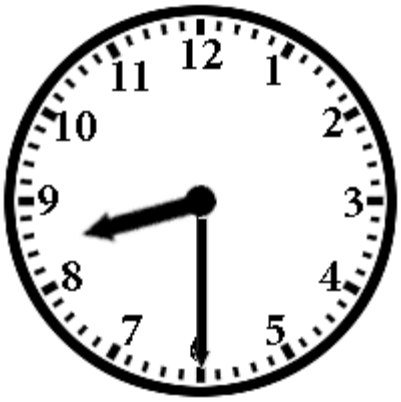

It's half past eight.

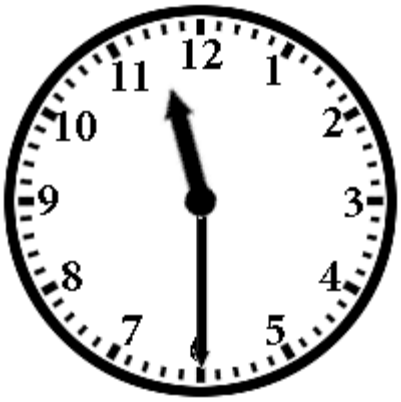

It's half past eleven.

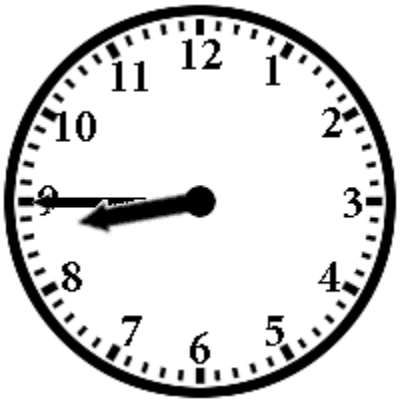

It's a quarter to nine.

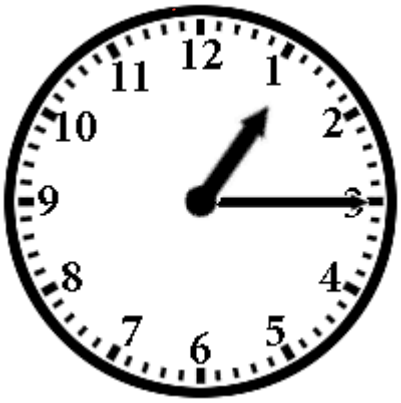

It's a quarter past one

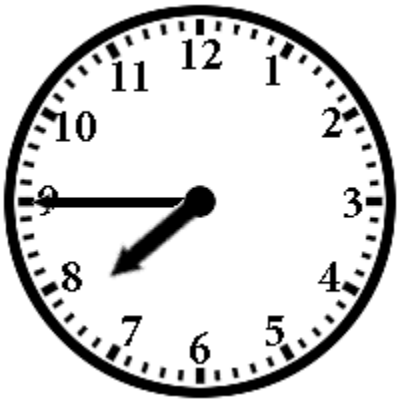

It's a quarter to nine.

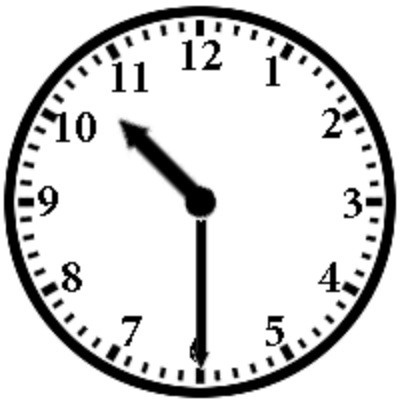

It's half past ten.

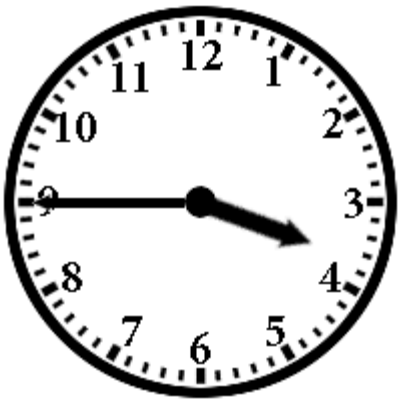

It's a quarter to four.

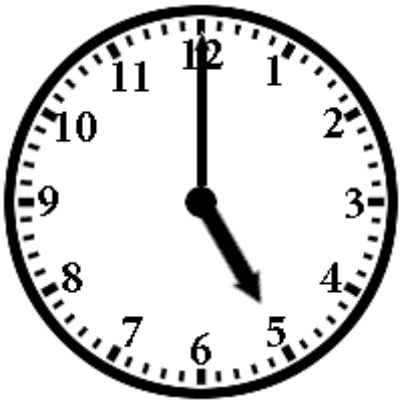

It's five o'clock.